Name: _____

CHAPTER 4 Counting and Numbers 0 to 10

Lesson 1 Composing and Decomposing 5

Count and write the number in each group.
Then, circle the animal that is different in each group.

1

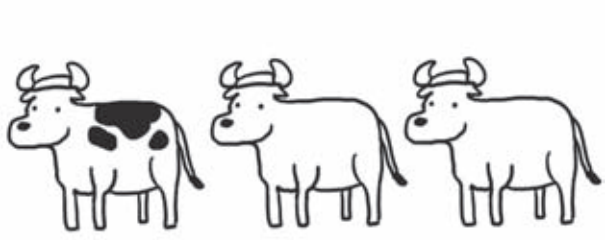

_____

2

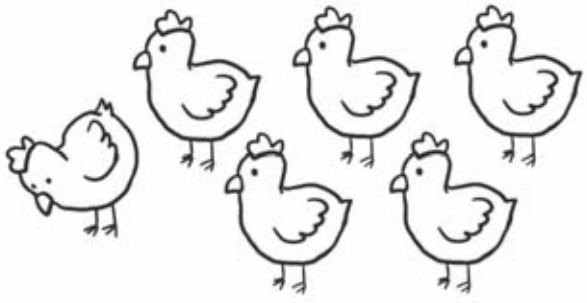

_____

3

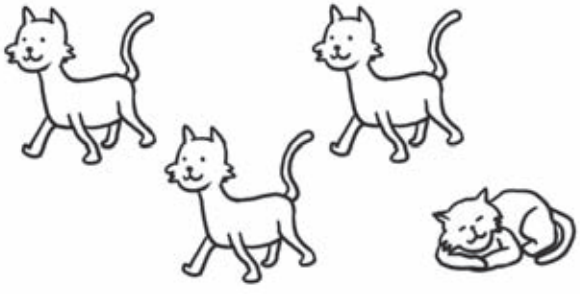

_____

4

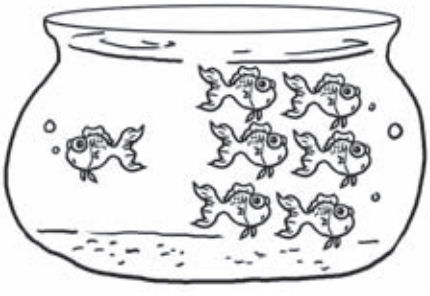

_____

© 2012 Marshall Cavendish International (Singapore) Private Limited. Copying is permitted; see page ii.

Name: _____

Draw a line to connect two clouds that add up to 5.

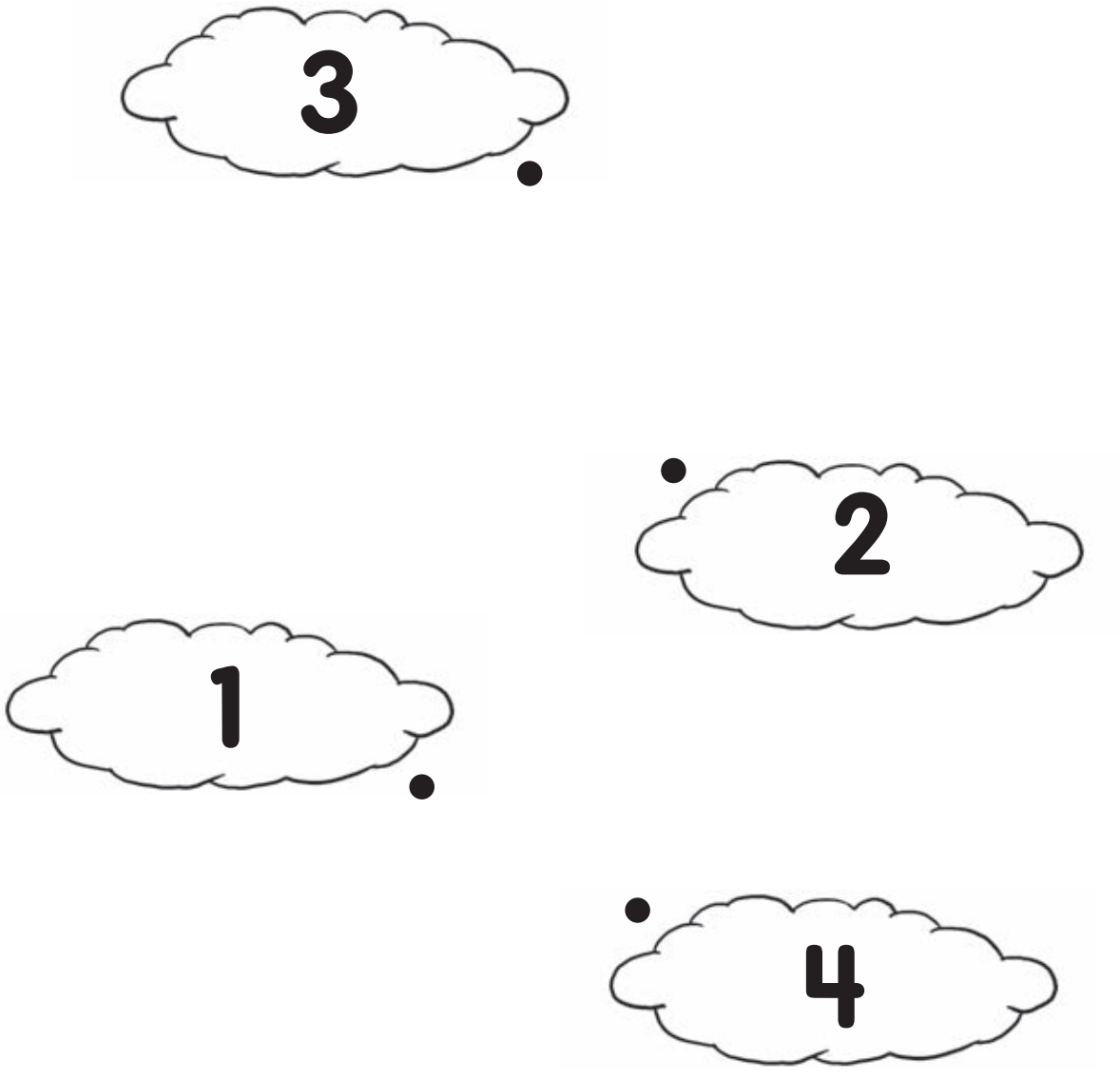

© 2012 Marshall Cavendish International (Singapore) Private Limited. Copying is permitted; see page ii.

Name: _____

Count and write.

1

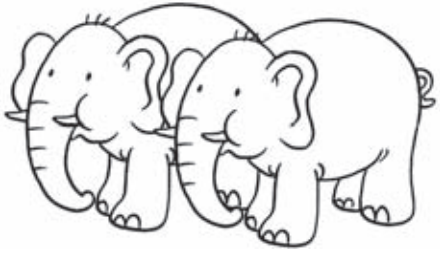

and

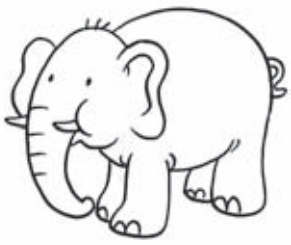

is

2

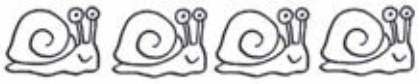

and

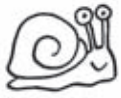

is

3

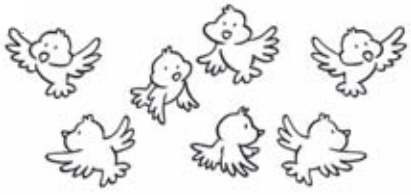

and

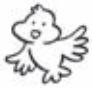

is

4

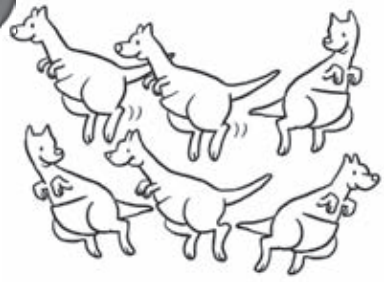

and

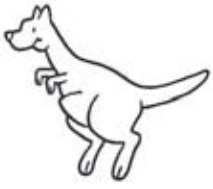

is

© 2012 Marshall Cavendish International (Singapore) Private Limited. Copying is permitted; see page ii.

Name: _____

Draw more to make 5.

1

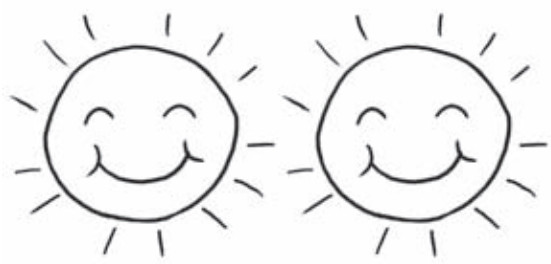

2

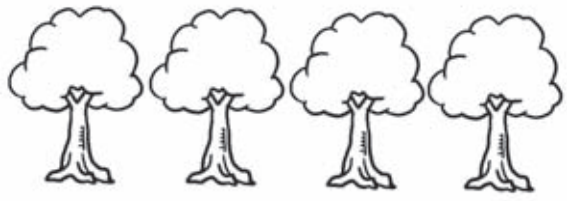

3

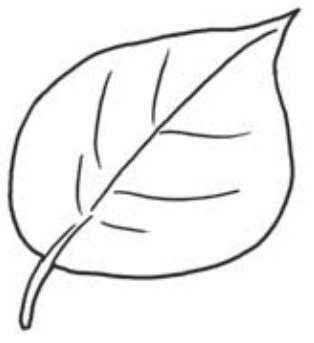

© 2012 Marshall Cavendish International (Singapore) Private Limited. Copying is permitted; see page ii.

Name: _____

Lesson 2 Counting and Ordering Up to 10

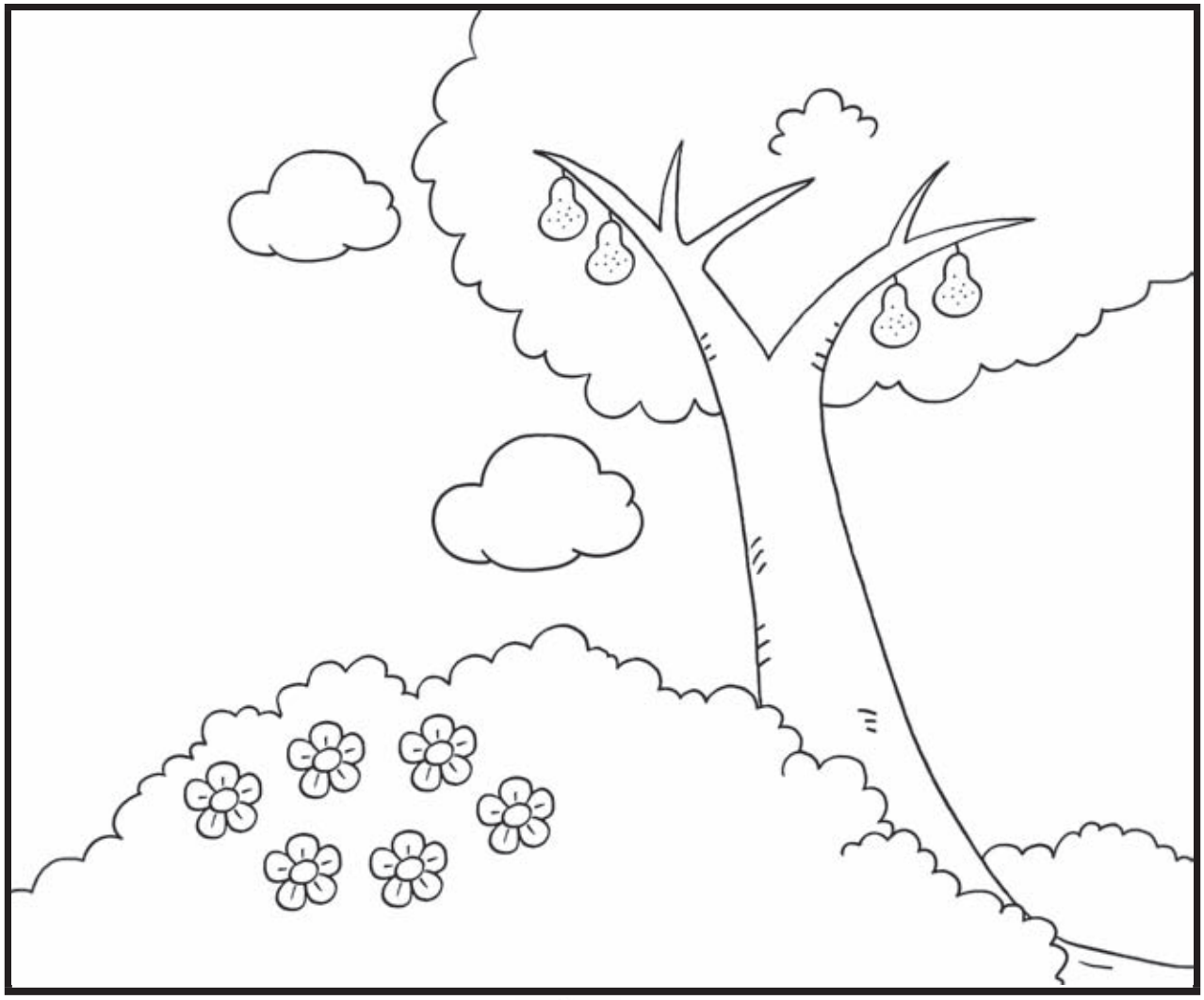

Draw one more , , and . Count.

1. There are _____ .
2. There are _____ .
3. There are _____ .

© 2012 Marshall Cavendish International (Singapore) Private Limited. Copying is permitted; see page ii.

Name: _____

What comes next? Fill in the blanks.

1

0 1 2 _____

2

7 8 9 _____

3

3 4 5 _____

4

5 6 7 _____

© 2012 Marshall Cavendish International (Singapore) Private Limited. Copying is permitted; see page ii.

Name: _____

Count and match to the correct number.

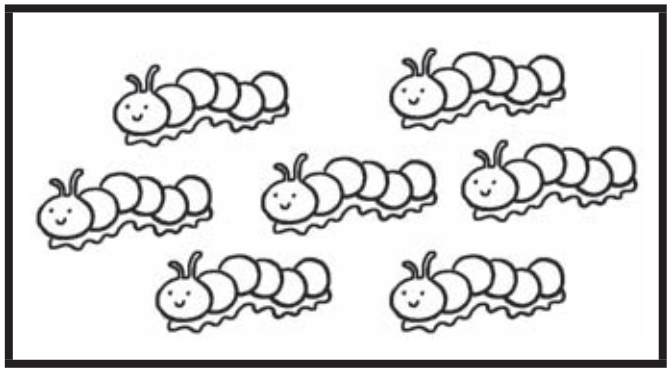

• • 9

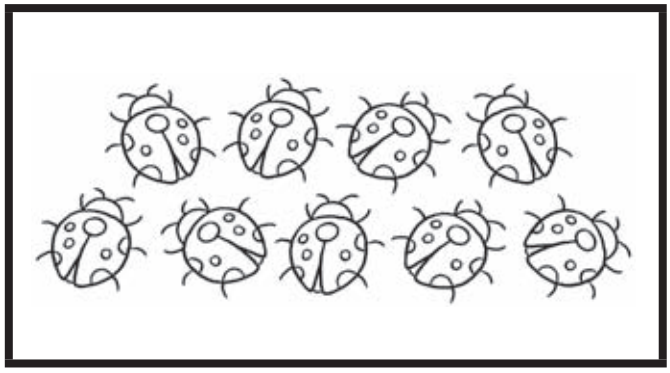

• • 3

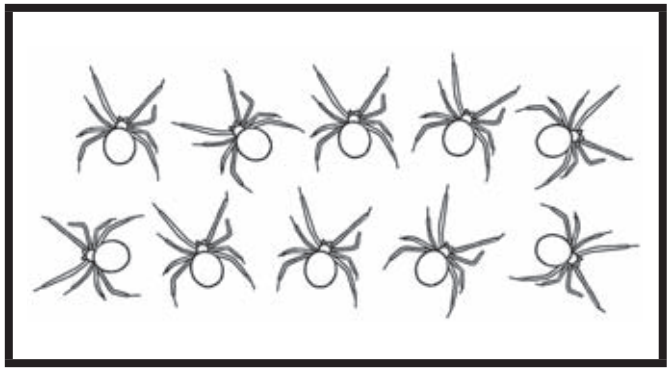

• • 10

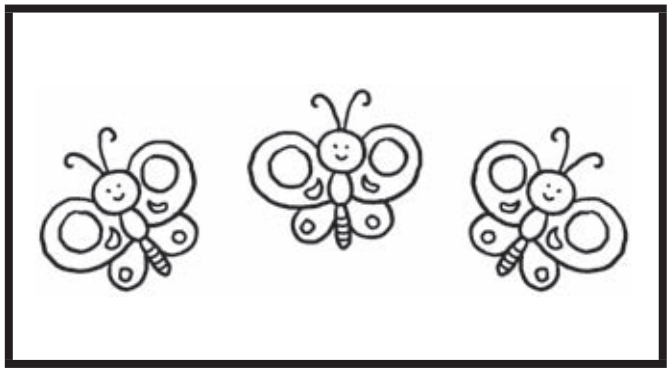

• • 7

© 2012 Marshall Cavendish International (Singapore) Private Limited. Copying is permitted; see page ii.

Name: _____

Lesson 3 Using Your Fingers and Toes to Count On

Who is showing 5 fingers? Color.

1

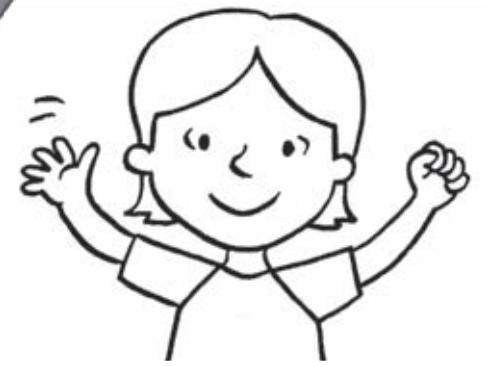

2

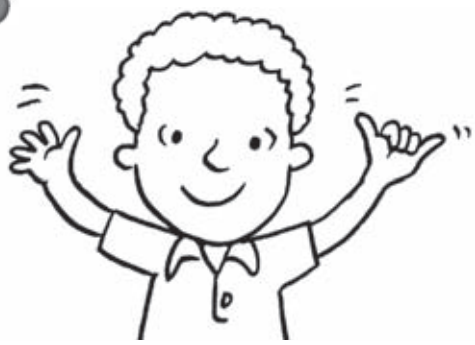

3

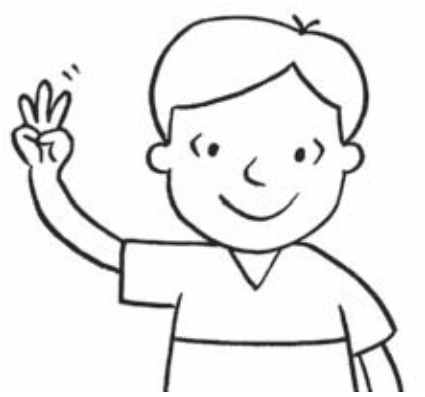

4

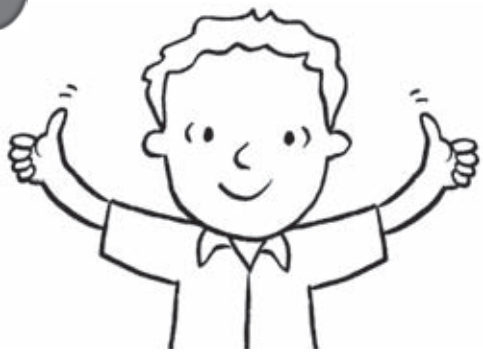

5

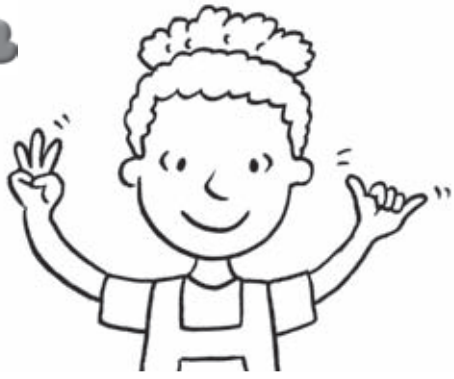

6

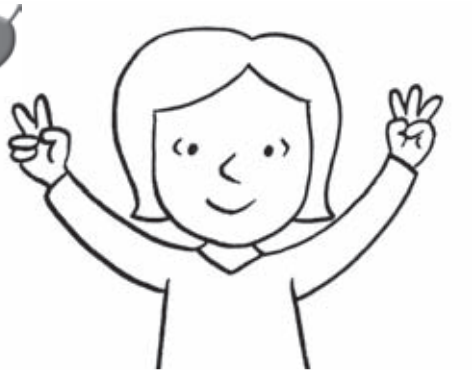

© 2012 Marshall Cavendish International (Singapore) Private Limited. Copying is permitted; see page ii.

Name: _____

Count and write.

1

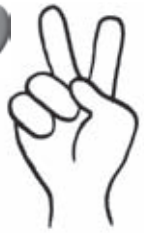

and

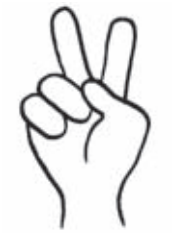

is

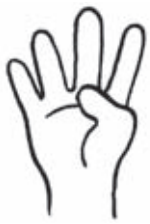

☐ and ☐ is ☐

2

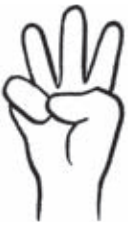

and

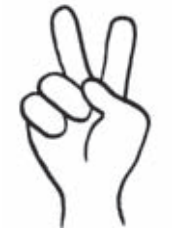

is

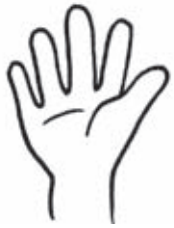

☐ and ☐ is ☐

3

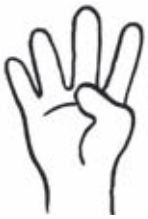

and

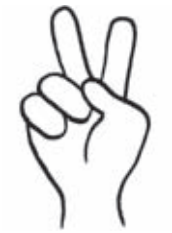

is

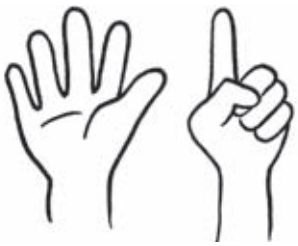

☐ and ☐ is ☐

© 2012 Marshall Cavendish International (Singapore) Private Limited. Copying is permitted; see page ii.

Name: _____

Lesson 4 Same Number and More

Which are the same? Color.

1

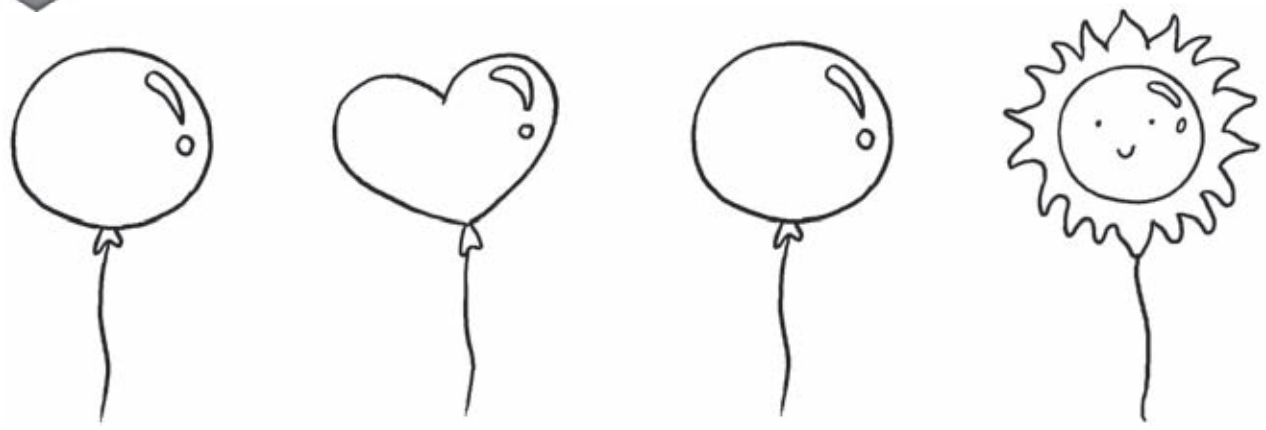

2

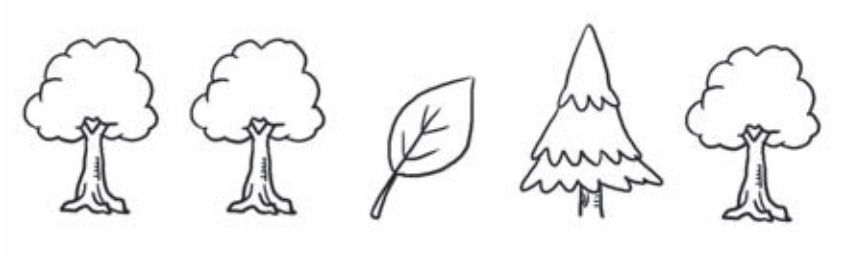

3

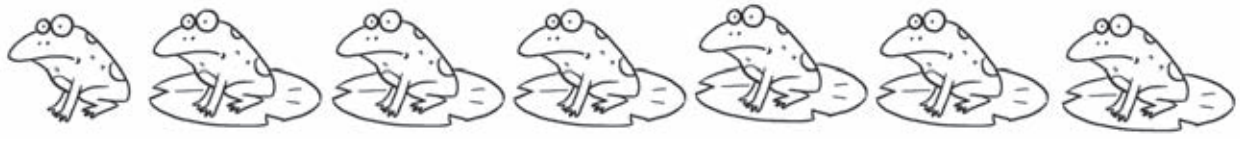

© 2012 Marshall Cavendish International (Singapore) Private Limited. Copying is permitted; see page ii.

Name: _____

Which has more? Circle.

1

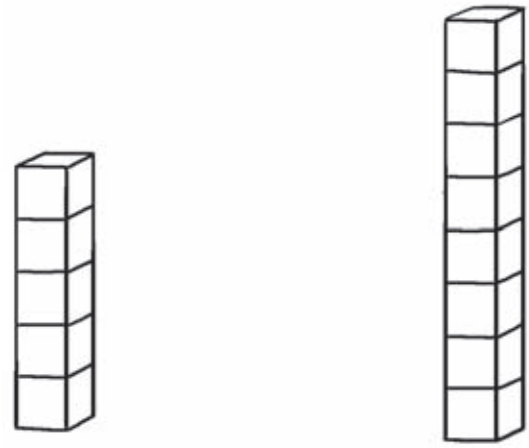

2

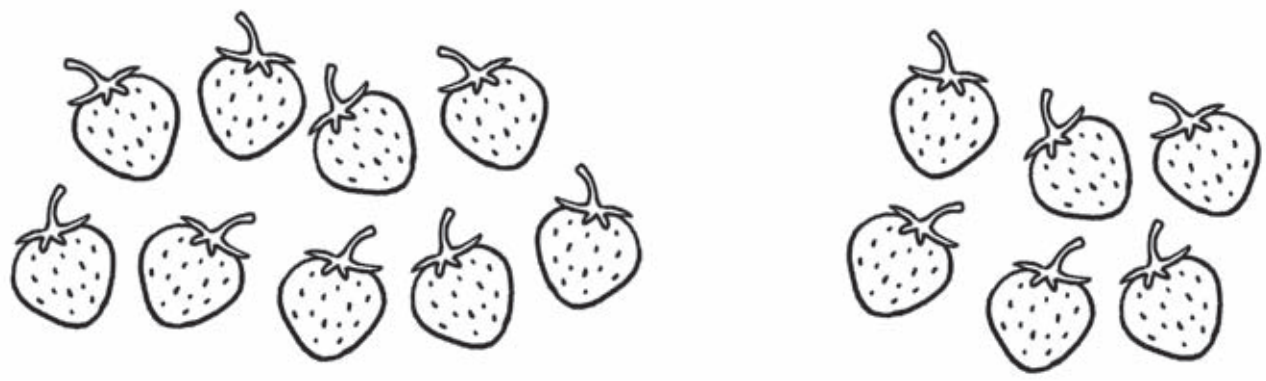

3

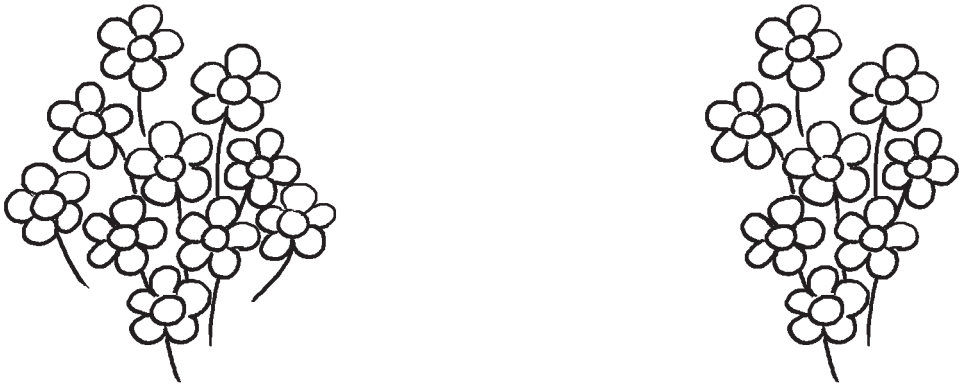

© 2012 Marshall Cavendish International (Singapore) Private Limited. Copying is permitted; see page ii.

Name: _____

How many more are needed? Count and write. Draw the missing objects.

1

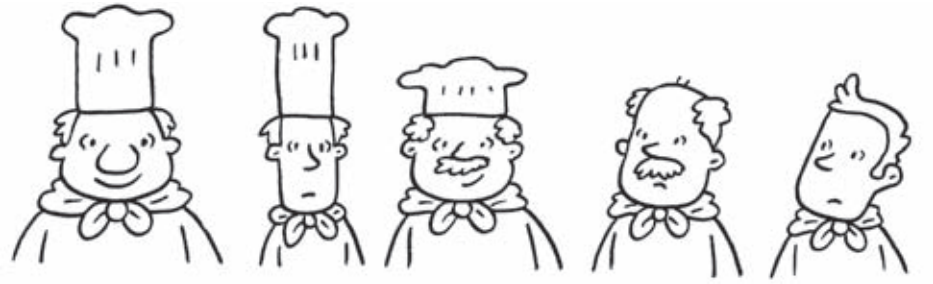

_____ more hats are needed.

2

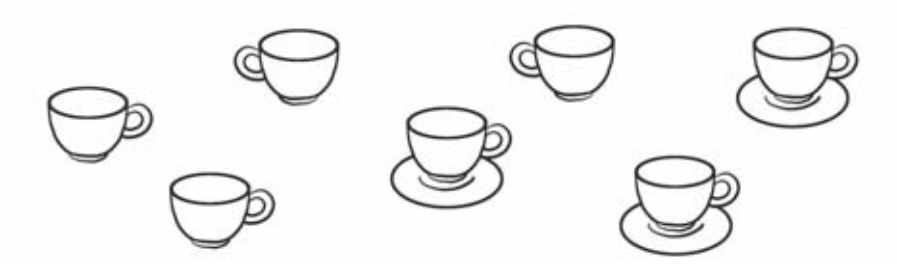

_____ more saucers are needed.

3

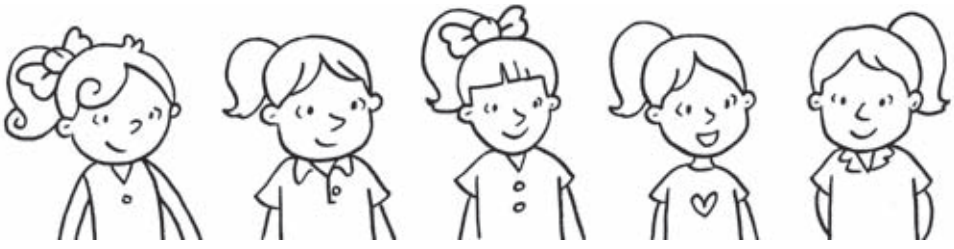

_____ more ribbons are needed.

4

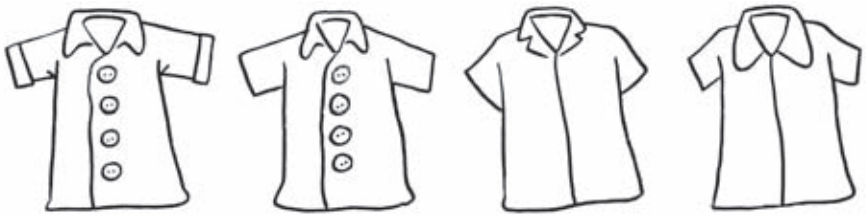

_____ more buttons are needed.

© 2012 Marshall Cavendish International (Singapore) Private Limited. Copying is permitted; see page ii.

Name: _____

Lesson 5 Fewer Than

Count and write. Then, ✔ the one with fewer.

1

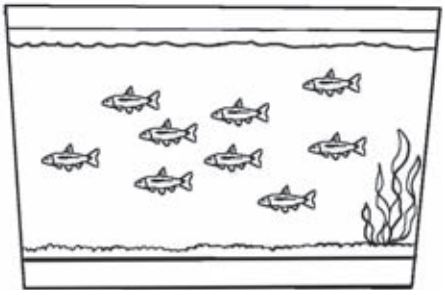

Tank A

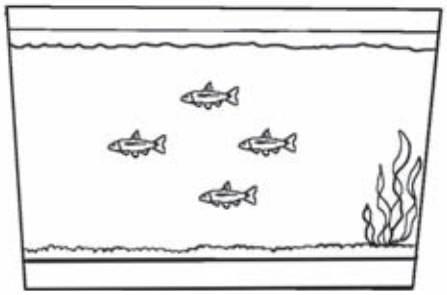

Tank B

There are _____ 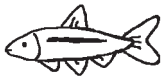 in Tank A.

There are _____ 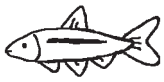 in Tank B.

2

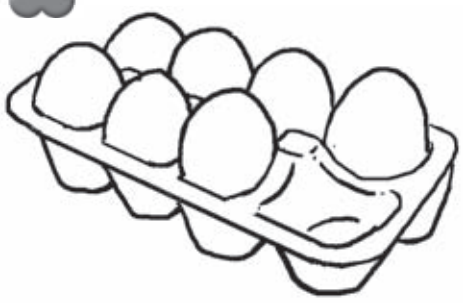

Tray A

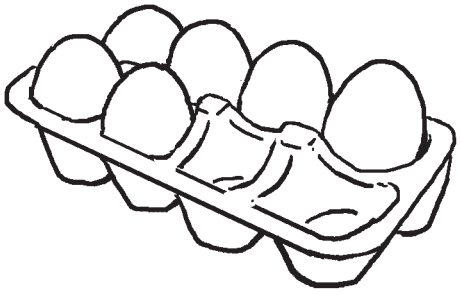

Tray B

There are _____ 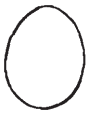 in Tray A.

There are _____ 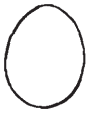 in Tray B.

© 2012 Marshall Cavendish International (Singapore) Private Limited. Copying is permitted; see page ii.

Name: _____

Draw fewer kites.

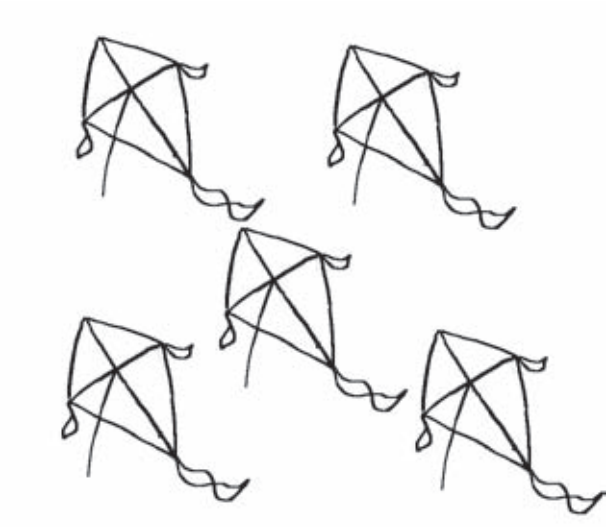

Draw more cups.

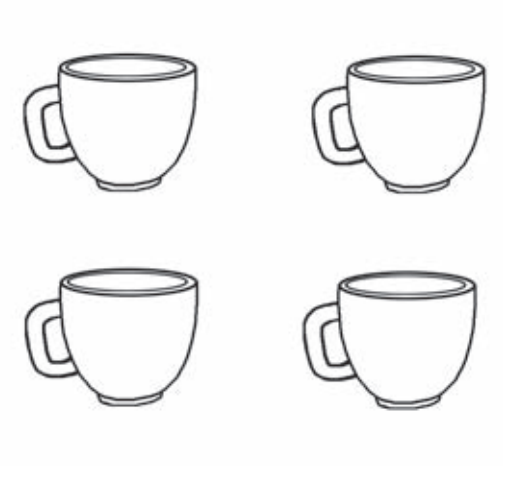

© 2012 Marshall Cavendish International (Singapore) Private Limited. Copying is permitted; see page ii.

Name: _____

Lesson 6 How Many in All?

Look at the picture.

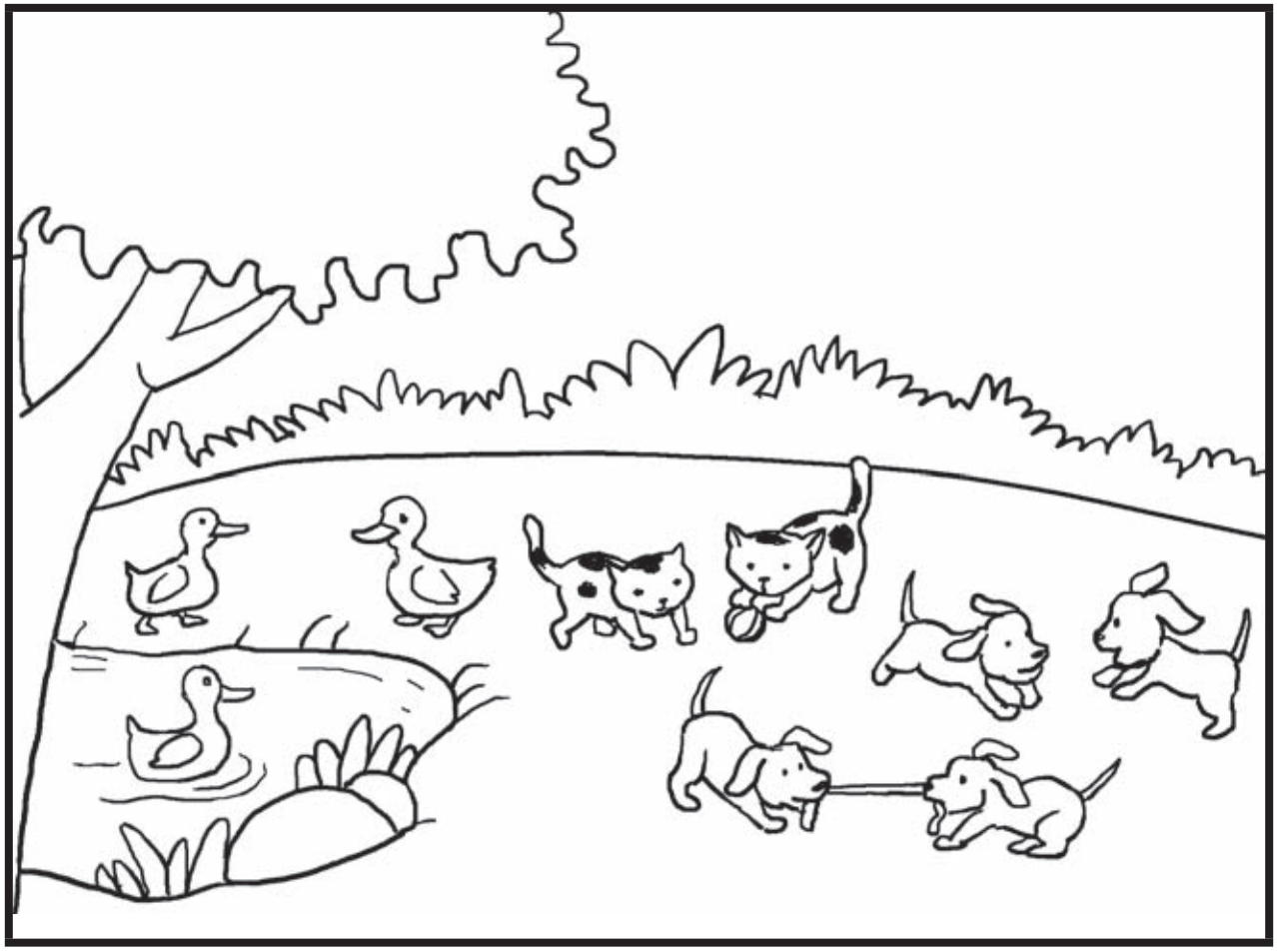

How many 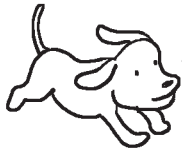 ? _____

How many 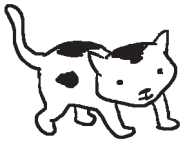 ? _____

How many 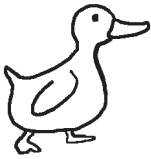 ? _____

© 2012 Marshall Cavendish International (Singapore) Private Limited. Copying is permitted; see page ii.

Name: _____

Draw one more. How many are there in all? Count and write.

1

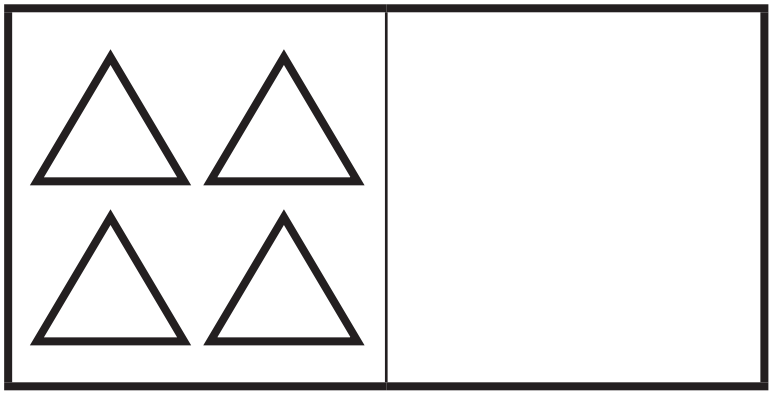

2

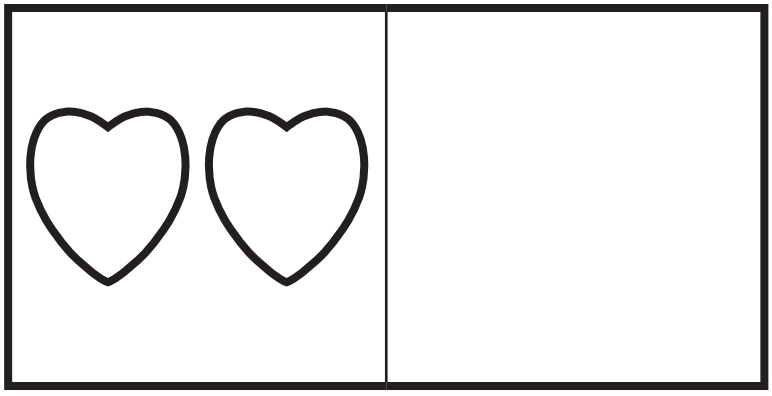

3

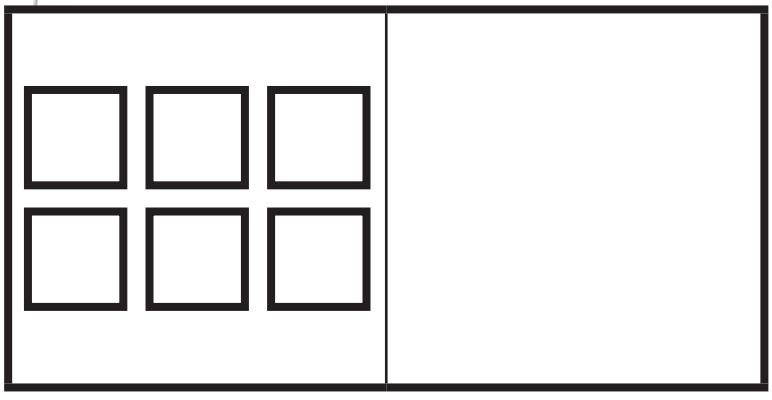

© 2012 Marshall Cavendish International (Singapore) Private Limited. Copying is permitted; see page ii.